Go'in Sailing

by Doug Bateman

Go'in Sailing

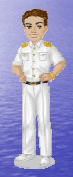

- Preparation
- Departing
- Cruising
- Anchoring
- Returning
- Racing
- Quiz
- Practice

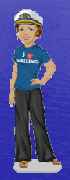

Go'in Sailing

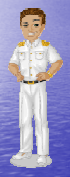

- Preparation

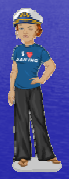

  - **What to Wear**

What to Wear

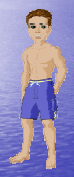

- Swimsuit

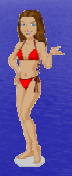

What to Wear

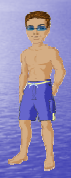

- Swimsuit

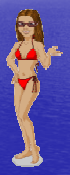

- Sunglasses

What to Wear

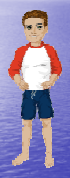

- Swimsuit
- Sunglasses

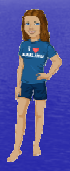

- T-Shirt & Shorts

What to Wear

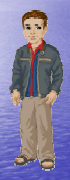

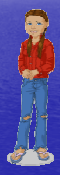

- Swimsuit
- Sunglasses
- T-Shirt & Shorts
- Warm Change of Clothes

What to Wear

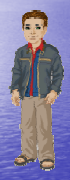

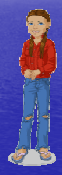

- Swimsuit
- Sunglasses
- T-Shirt & Shorts
- Warm Change of Clothes
- Non-Marking Shoes

What to Wear

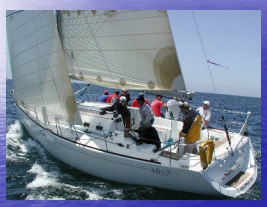

- Swimsuit
- Sunglasses
- T-Shirt & Shorts
- Warm Clothes
- Non-Marking Shoes
- Foul Weather Geer

Go'in Sailing

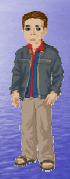

- Preparation
  - What to Wear
  - **What to Bring**

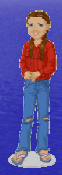

What to Bring

- Towel
- Sunblock
- Food
  - Cheese
  - Sandwiches
  - Steaks
- Music

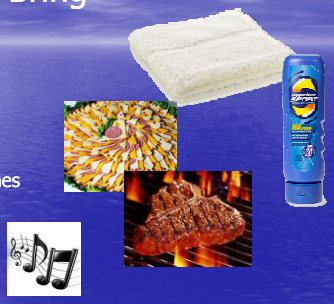

What to Bring

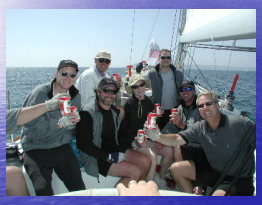

- Drink
  - Coffee
  - Perrier
  - Beer and Wine
- Corkscrew and Bottlecap Opener
- Lots and Lots of Water

Go'in Sailing

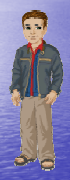

- Preparation
  - What to Wear
  - What to Bring
  - **Talk'n Like a Sailor**

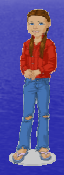

Talk like a Sailor

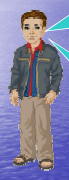

Connect the boom to the Gooseneck…

The Gooseneck!… Right next to the Cunningham!

The what?!?

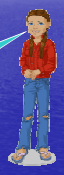

Parts of the Boat

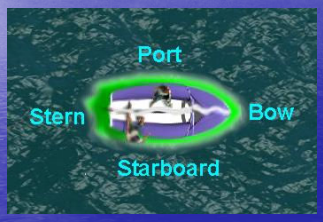

Parts of the Boat

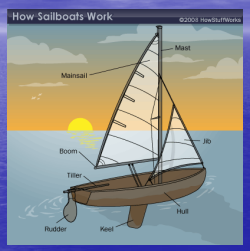

Parts of the Boat

- There are no "Ropes" on a Boat
- Halyard – Raises the Sail
- Sheet – Pulls in the Sail or lets it out
- Usage: "Main Sheet", "Jib Sheet", etc.

Parts of the Boat

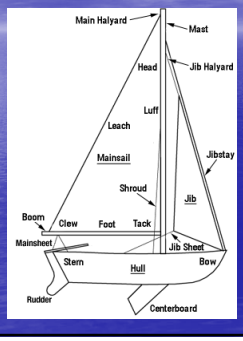

The Galley

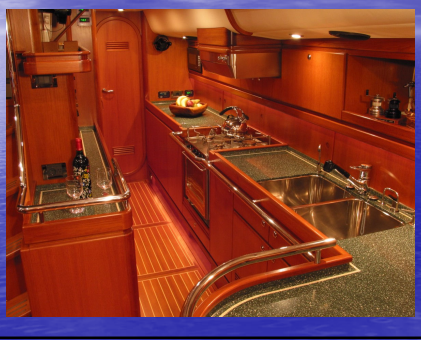

The Head

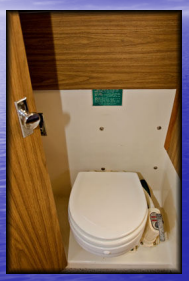

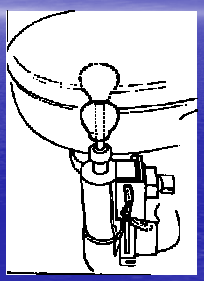

Other "Sailor Speak"?

Go'in Sailing

- Preparation
- Departing
  - **Boarding**

Boarding

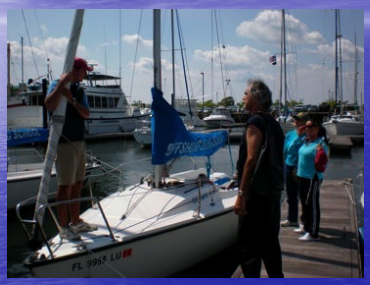

Boarding

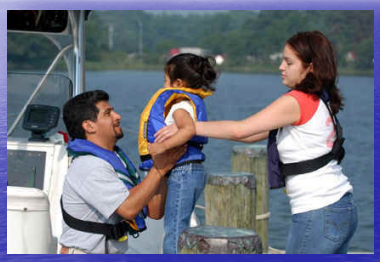

Go'in Sailing

- Preparation
- Departing
  - Boarding
  - **Stowing Gear**

Stowing Gear

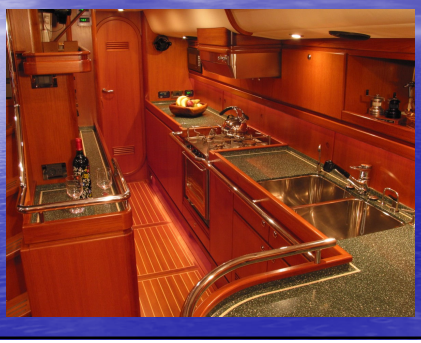

Stowing Gear

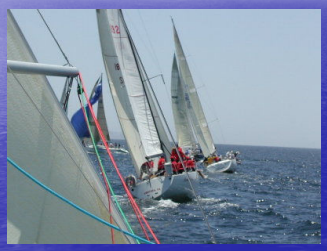

Stowing Gear

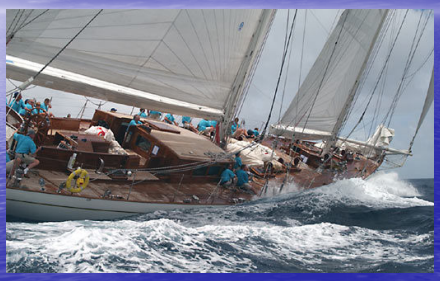

Stowing Gear

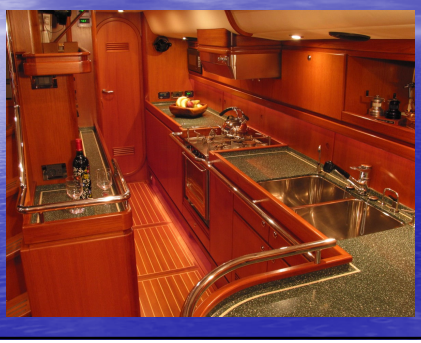

Go'in Sailing

- Preparation
- Departing
  - Boarding
  - Stowing Gear
  - **Saftey Check**

Safety Equiptment

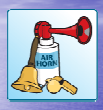

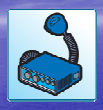
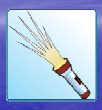
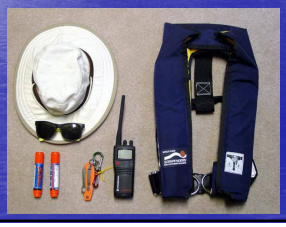

Go'in Sailing

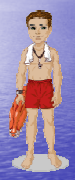

- Preparation
- Departing
  - Boarding
  - Stowing Gear
  - Saftey Gear

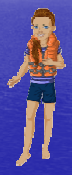

  - **Personal Floation Devices (PFDs)**

Type III PFD – Limited Buyancy

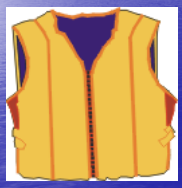
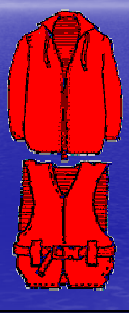

Type II PFD – Near Shore

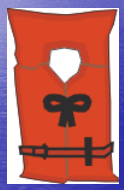
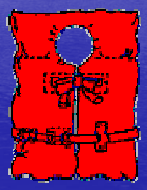

Type I PFD – Deep Sea

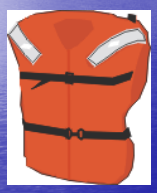
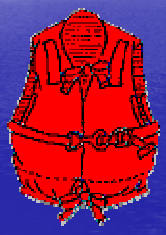

Type IV PFD - Throwable

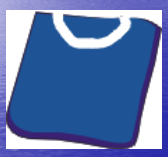
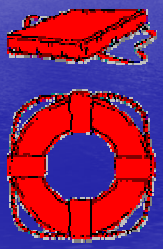

Type V PFD – Special Use

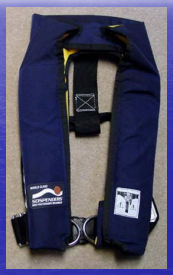

Go'in Sailing

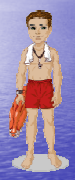

- Preparation
- Departing
  - Boarding
  - Stowing Gear
  - Saftey Gear
  - Personal Floation Devices
  - **Casting Off**

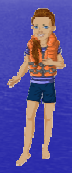

Casting Off

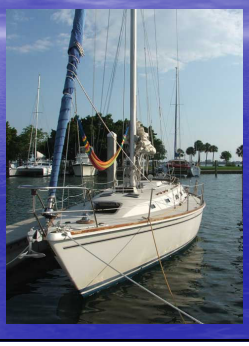

Casting Off

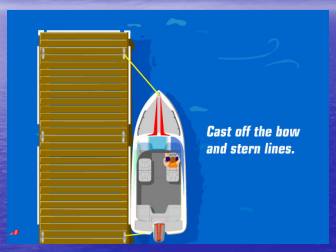

Go'in Sailing

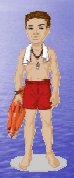

- Preparation
- Departing
  - Boarding
  - Stowing Gear
  - Saftey Gear
  - Personal Floation Devices
  - Casting Off
  - **Hoisting Sails**

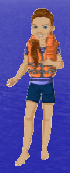

Hoisting Sales

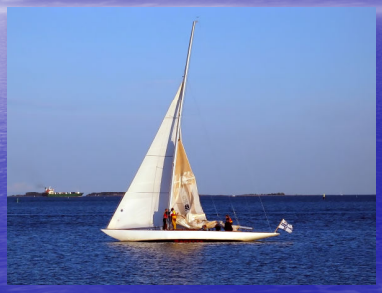

Hoisting Sails

- Motor directly into the Wind
- Raise the main
- Start sailing
- Raise or Unfurl the Jib

Hoisting Sails

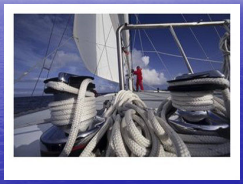

Hoisting Sails

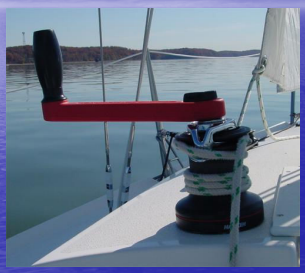

Go'in Sailing

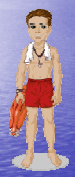

- Preparation
- Departing
- Cruising

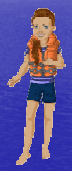

Cruising

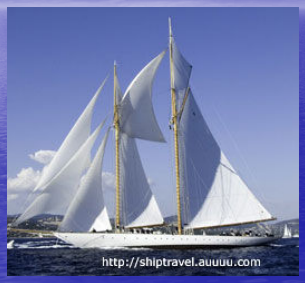

Go'in Sailing

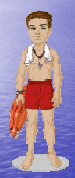

- Preparation
- Departing
- Cruising
  - Crew

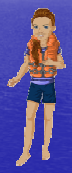

Crew

- Steering
- Mailsail Trim
- Jib Trim
- Navigator
- Skipper

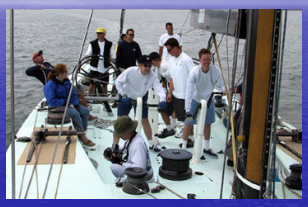

Crew

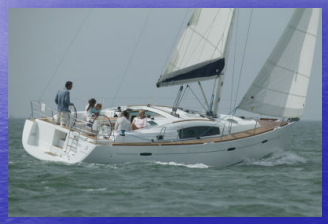

Using the Wench

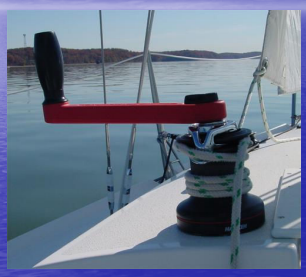

Go'in Sailing

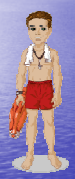

- Preparation
- Departing
- Cruising
  - Crew
  - Sailing to a Point

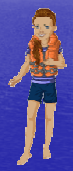

Sailing to a Point

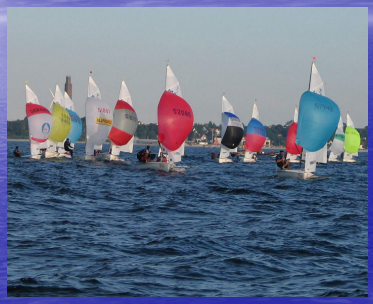

Points of Sail

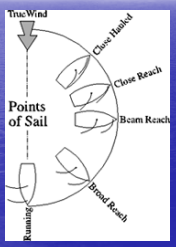

Points of Sale

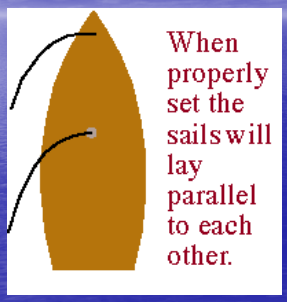

Telltales

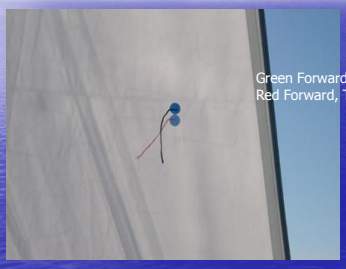

Can't Go Upwind

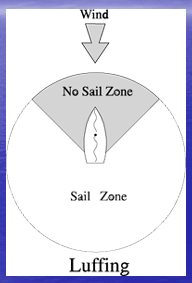

Go'in Sailing

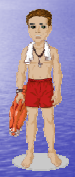

- Preparation
- Departing
- Cruising
  - Crew
  - Sailing to a Point

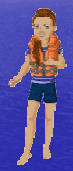

  - Turning

Tacking

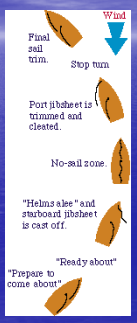

Jibing

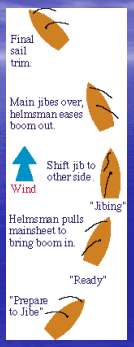

Review

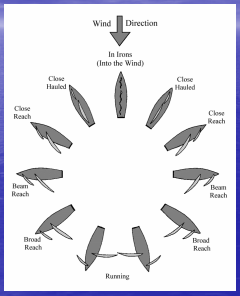

Go'in Sailing

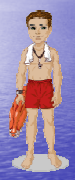

- Preparation
- Departing
- Cruising
  - Crew
  - Sailing to a Point
  - Turning

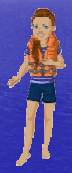

  - Man over Board Drill

Man Over Board!

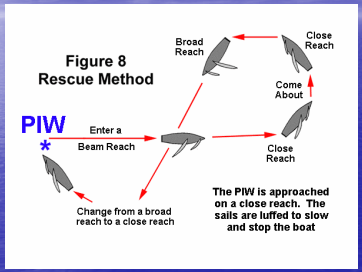

Go'in Sailing

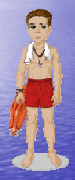

- Preparation
- Departing
- Cruising
  - Crew
  - Sailing to a Point
  - Turning
  - Man over Board Drill
  - Rules for Right of Way

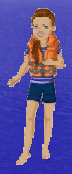

Port Tack Yields to Starboard

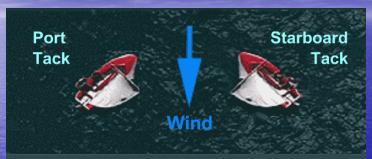

A sailboat on a port tack shall keep clear of a sailboat on a starboard tack.

Port Yields to Starboard

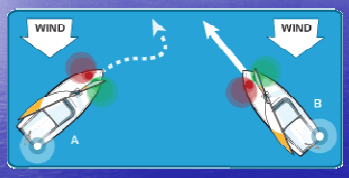

Windward Yields to Leeward

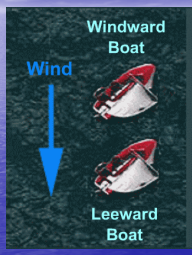

When both boats are on the same tack, the boat that is to windward shall keep clear of the boat to leeward.

Motor Yields to Sail

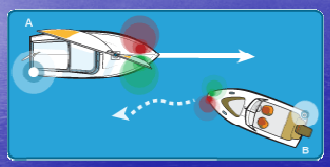

Everyone Avoids a Ship

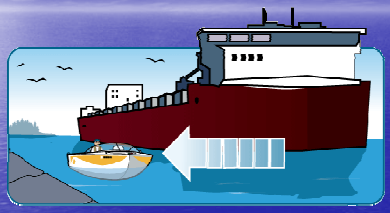

When Motoring

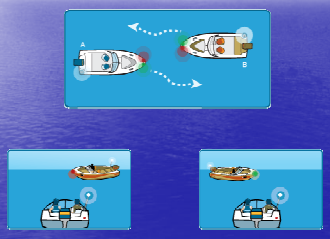

Go'in Sailing

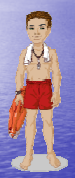

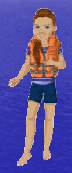

- Preparation
- Departing
- Cruising
- **Anchoring**

Anchoring

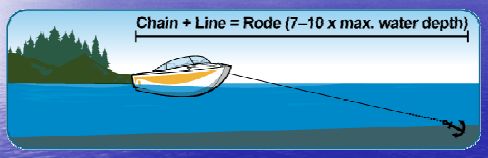

Anchoring

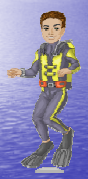

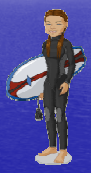

- Swimming
- Drinking
- Watch the Sunset
- Steaks on the Propane Grill
- Lots of Fun!

Go'in Sailing

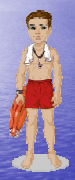

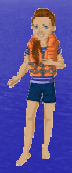

- Preparation
- Departing
- Cruising
- Anchoring
- **Returning**

Go'in Sailing

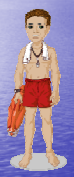

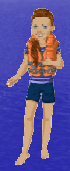

- Preparation
- Departing
- Cruising
- Anchoring
- Returning
  - **Navigation**

Navigation Aides

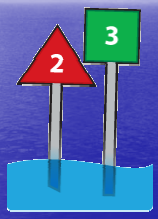

Red-Right-Return

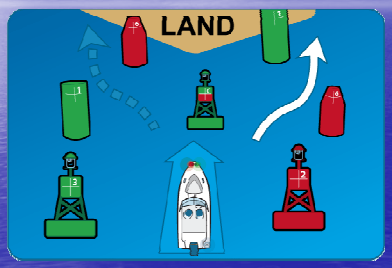

Go'in Sailing

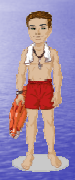

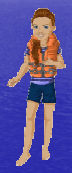

- Preparation
- Departing
- Cruising
- Anchoring
- Returning
  - Navigation
  - **Night Lighting**

Night Lighting

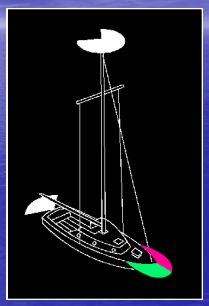

Night Lighting

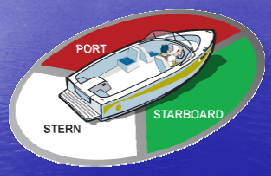

Night Lighting

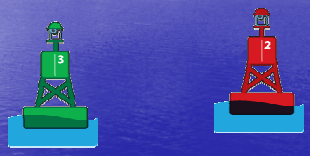

On the Return Trip

- Drop the Sails
- Pack Up
- Cleanup Inside the Boat
- Be Ready Before You Reach Dock

Go'in Sailing

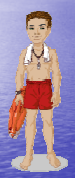

- Departing
- Cruising
- Anchoring
- Returning
  - Navigation
  - Night Lighting
  - Docking

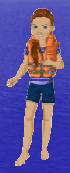

Docking

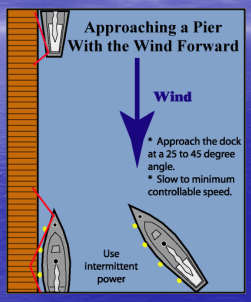

Docking

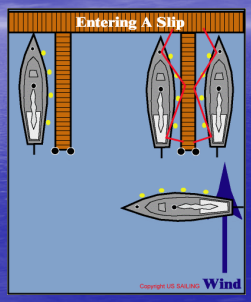

Tying a Cleat

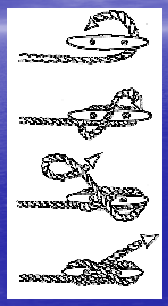

Scrub the Deck

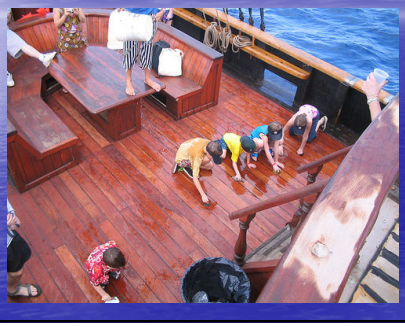

After Sun

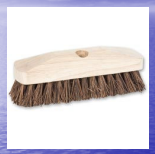

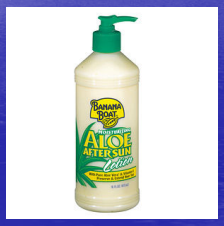

Go'in Sailing

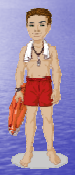

- Preparation
- Departing
- Cruising
- Anchoring
- Returning
- Racing

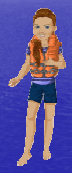

Course

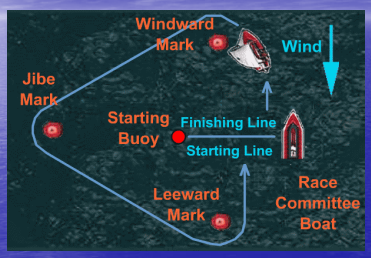

Spinnakers

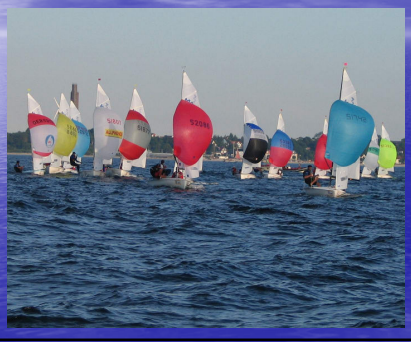

Hiking Out

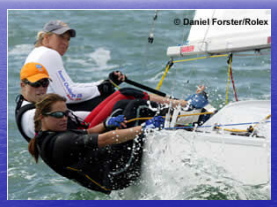

Overtaking

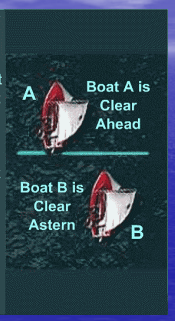

When both boats are on the same tack, the boat clear astern shall keep clear of the boat it is overtaking. It cannot run into the back of the boat it is overtaking. But unlike the rules of the road, once the boat astern overlaps the overtaken boat, this rule switches off and the windward-leeward rule turns on where the windward boat shall keep clear.

America's Cup

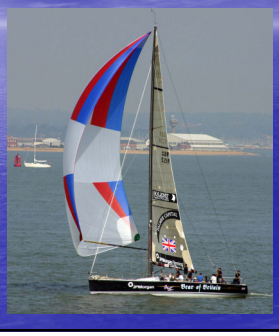

Dennis Conner

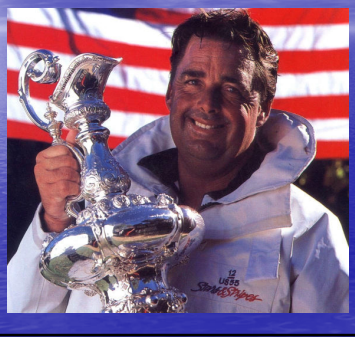

Go'in Sailing

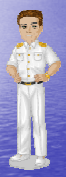

- Preparation
- Departing
- Cruising
- Anchoring
- Returning
- Racing
- **Quiz**

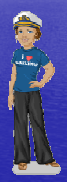

Quiz Question 1

The left side of the boat is called ?

a) Starboard.
b) Port.
c) The bow.
d) The Stern

Quiz Question 2

The line which pulls in / trims the sails is called a :

a) Sheet
b) Jib.
c) Halyard.
d) Mainsail Rope.
e) Bed.

Quiz Question 3

A boat is on a starboard tack when:

a) The sail is on the right side of the boat
b) The wind is blowing from the right side of the boat

Quiz Question 4

The left side of the boat is called ?

a) Starboard.
b) Port.
c) The bow.
d) The Stern

Quiz Question 5

When returning to harbor, the red marks are on the right hand side:

a) True.
b) False.

Quiz Question 6

Which statement is TRUE regarding the rules of the road? (Select Best Answer)

a) A sailboat on a starboard tack gives way to a sailboat on a port tack..
b) If on the same tack, the downwind boat gives way to the upwind boat.
c) A sailboat on a port tack gives way to a sailboat on a starboard tack..
d) If on the same tack, the upwind (windward) boat gives way to the downwind boat.
e) The first and second answers are correct.
f) The third and fourth answers are correct.

Quiz Question 7

When running the line around the wench, you should turn the line:

a) 3 times clockwise
b) 3 times counter-clockwise

Go'in Sailing

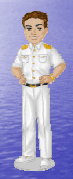

- Preparation
- Departing
- Cruising
- Anchoring
- Returning
- Racing
- Quiz
- **Practice**

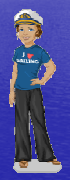

Practice

- UBC Sailing Club
- CS Grad Sailing Trip
  - Estimated Date: 15 days from now
- Practice Drinking
  - Koerner's Pub Tonight at 6:30p